サイコロ裏目計算 たし算1

★サイコロは反対側の目を足すと「**7**」になります。それぞれのサイコロの裏目を考えながら計算をしてください。

例）

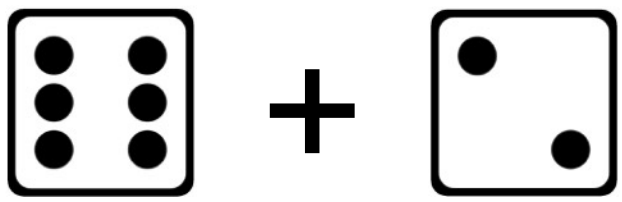

裏目　1 ＋ 5 ＝ 6

①

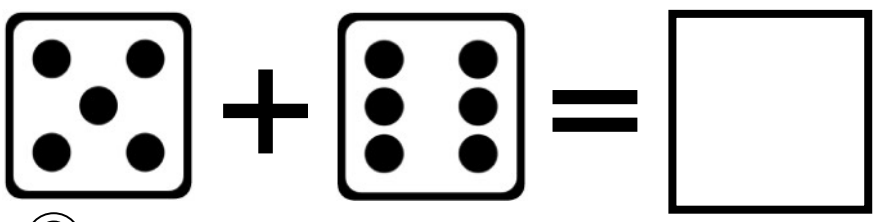

②

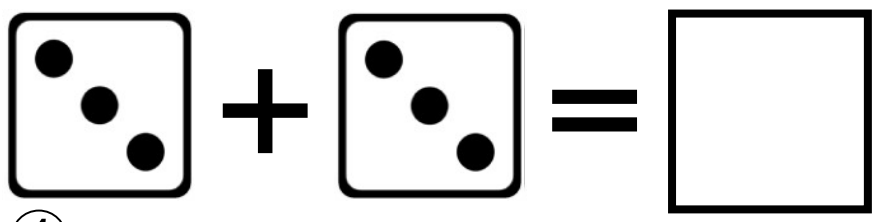

③

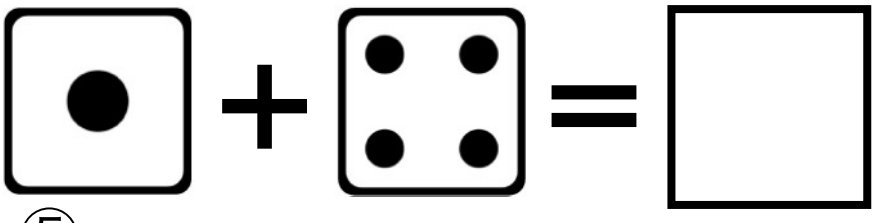

④

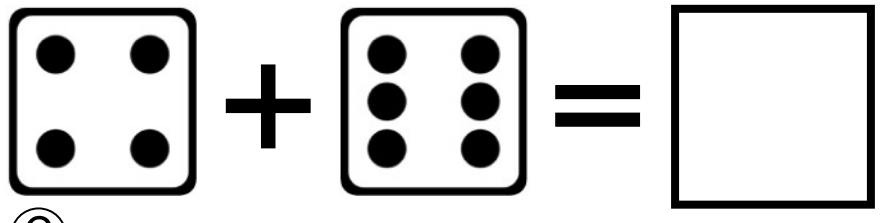

⑤

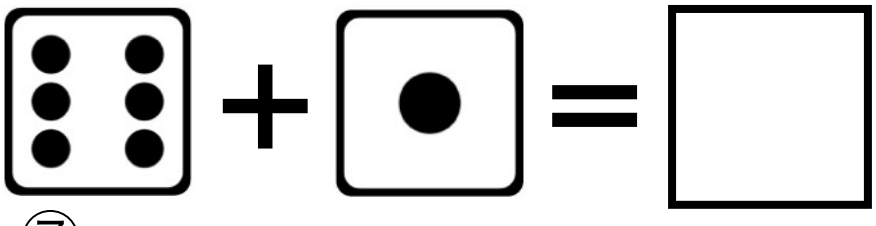

⑥

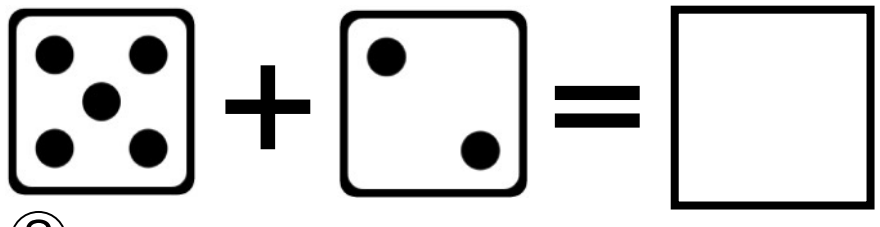

⑦

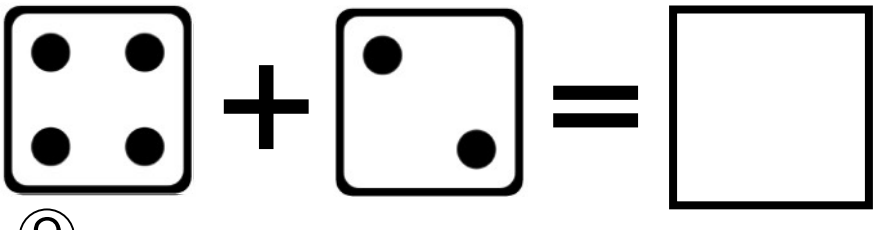

⑧

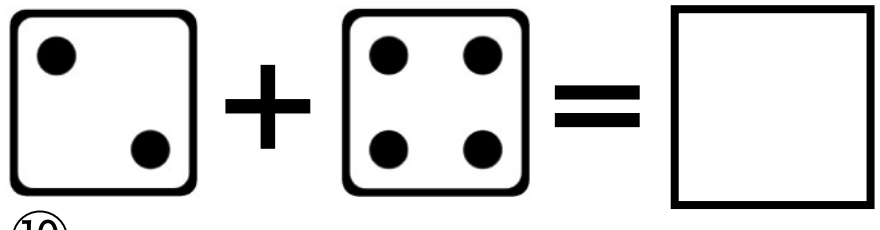

⑨

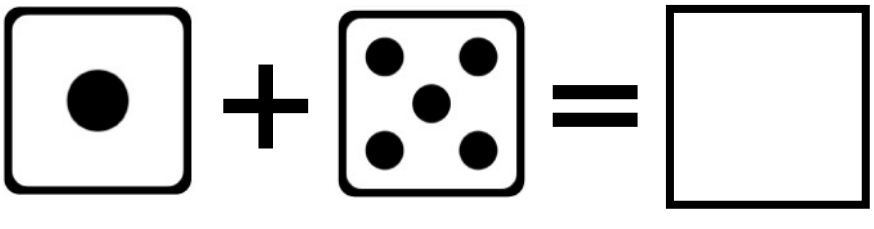

⑩

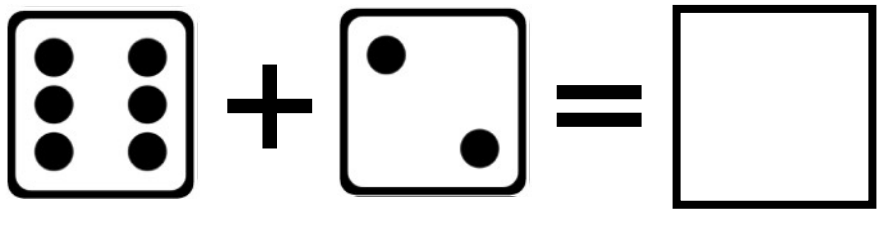

認知症お助け隊
ドングリマツリ
https://kawaguchi-website.jp