サイコロ裏目計算 ひき算12

★サイコロは反対側の目を足すと**「7」**になります。それぞれのサイコロの裏目を考えながら計算をしてください。

例）

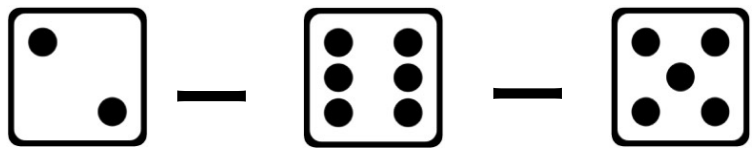

裏目　5 － 1 － 2 ＝ 2

①

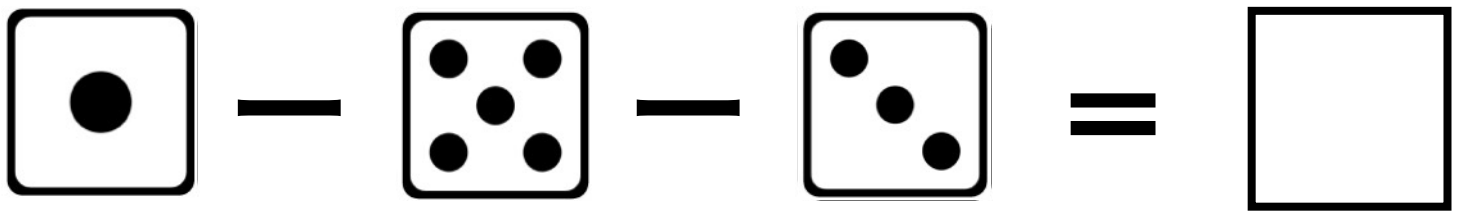

②

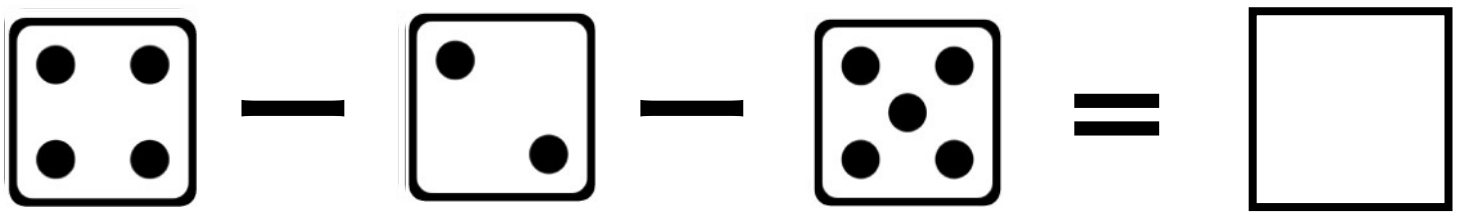

③

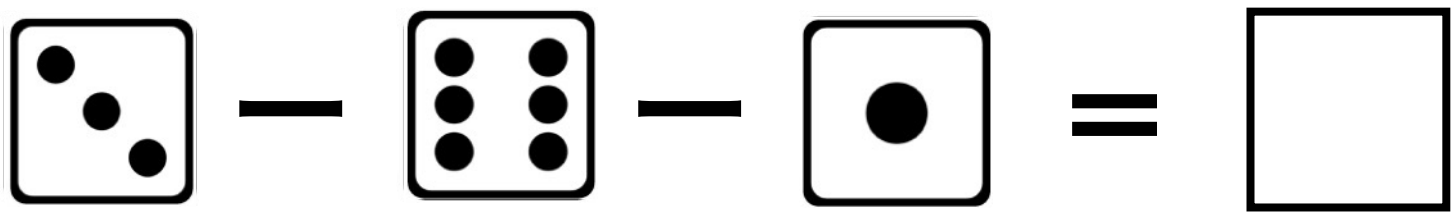

④

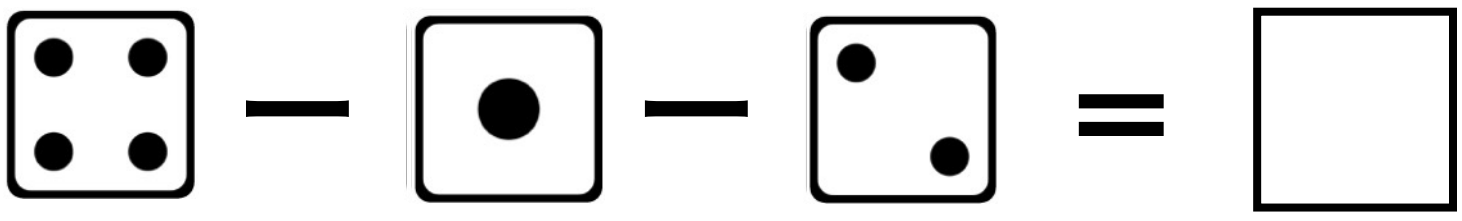

⑤

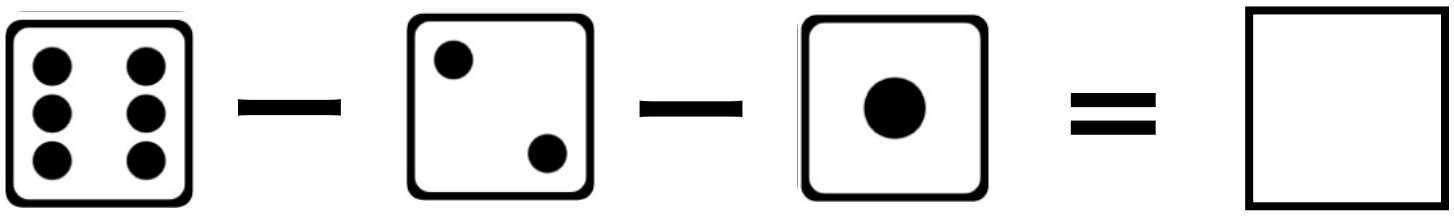

⑥

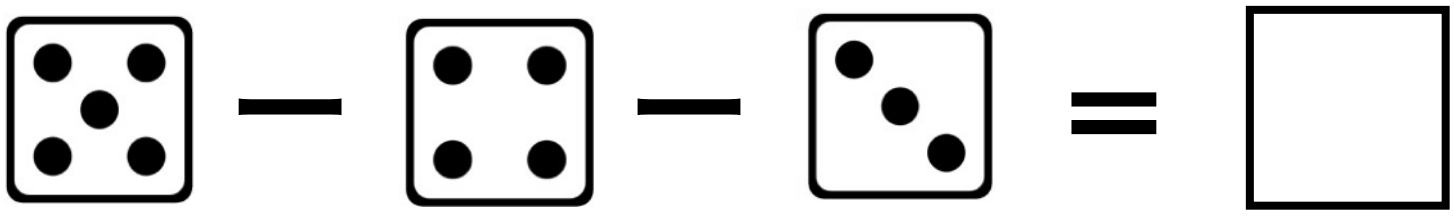

認知症お助け隊
ドングリマツリ
https://kawaguchi-website.jp