サイコロ裏目計算 たし算・ひき算10

★サイコロは表側と裏側の目を足すと合計で**「7」**になります。それぞれのサイコロの裏目を考えながら計算をしてください。

例）

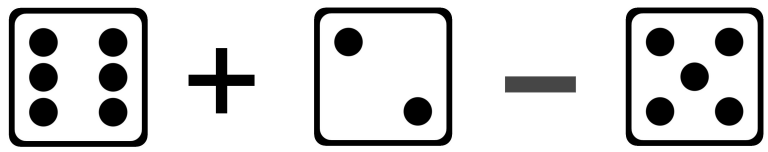

裏目　1 ＋ 5 － 2 ＝ 4

①

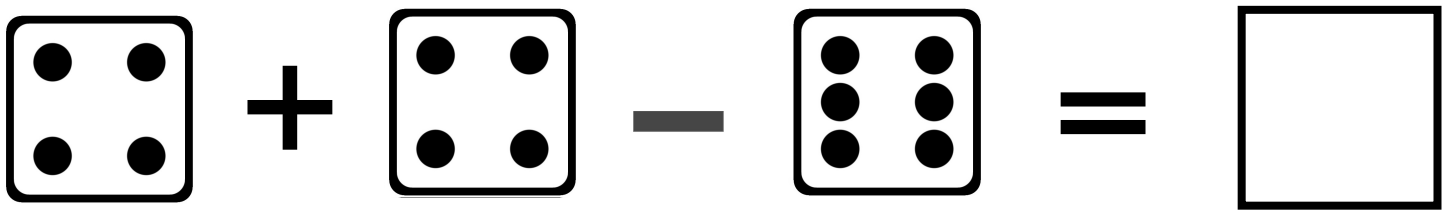

②

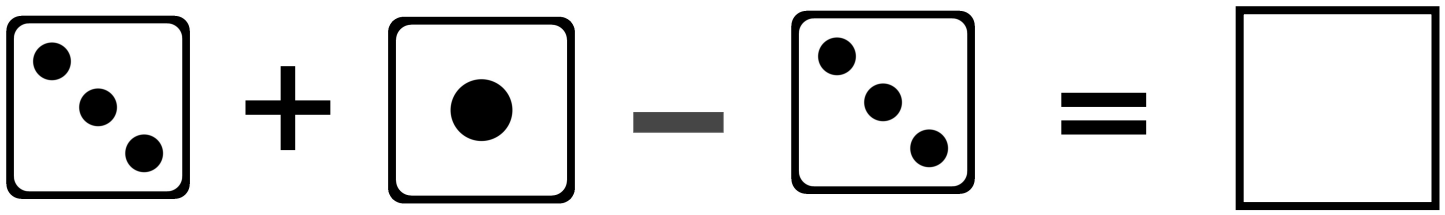

③

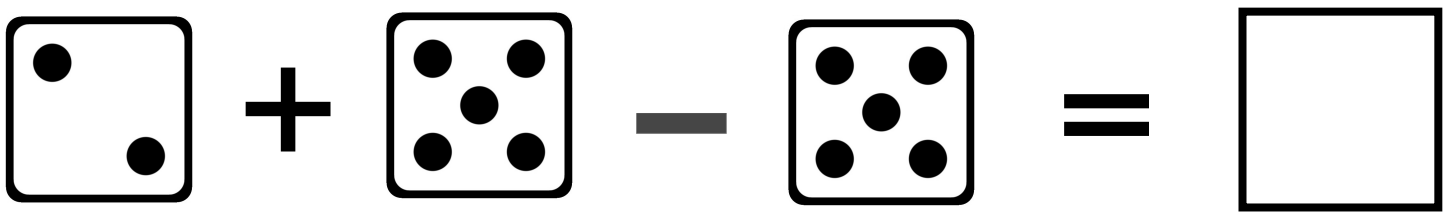

④

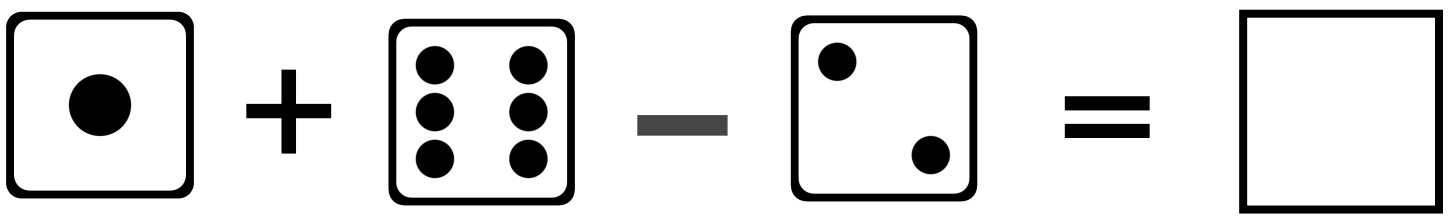

⑤

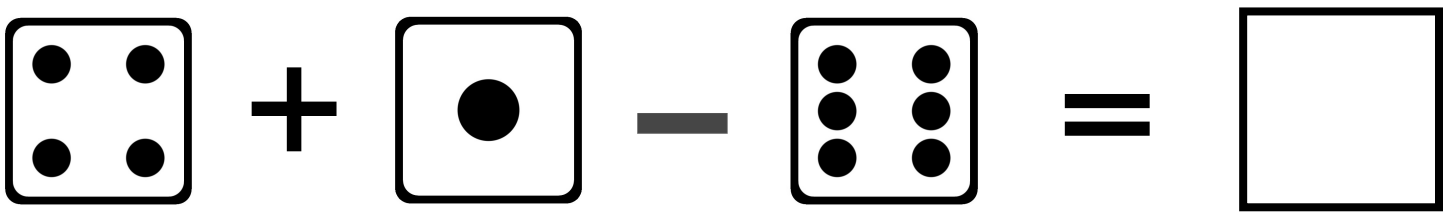

⑥

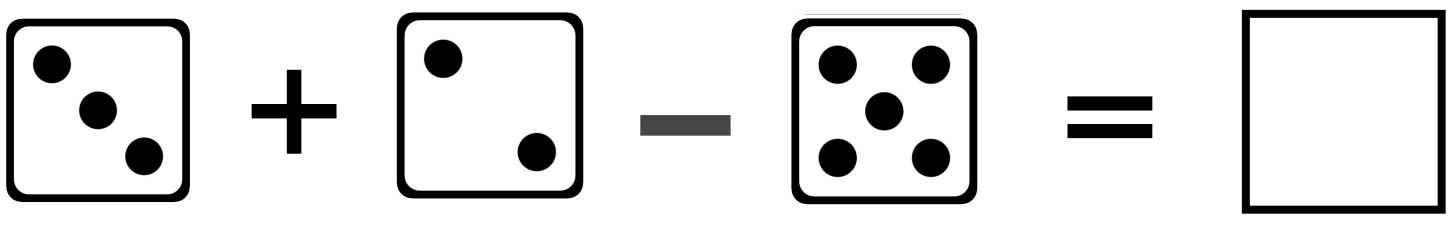

認知症お助け隊
ドングリマツリ
https://kawaguchi-website.jp